TeachifyMe.com
Study The Smarter Way

Cambridge International AS Level

Cambridge International Examinations
Cambridge International Advanced Subsidiary Level

MATHEMATICS **9709/23**

Paper 2 Pure Mathematics 2 **(P2)** **May/June 2016**

1 hour 15 minutes

Additional Materials: List of Formulae (MF9)

READ THESE INSTRUCTIONS FIRST

An answer booklet is provided inside this question paper. You should follow the instructions on the front cover of the answer booklet. If you need additional answer paper ask the invigilator for a continuation booklet.

Answer **all** the questions.
Give non-exact numerical answers correct to 3 significant figures, or 1 decimal place in the case of angles in degrees, unless a different level of accuracy is specified in the question.
The use of an electronic calculator is expected, where appropriate.
You are reminded of the need for clear presentation in your answers.

At the end of the examination, fasten all your work securely together.
The number of marks is given in brackets [ ] at the end of each question or part question.
The total number of marks for this paper is 50.

This document consists of **3** printed pages, **1** blank page and **1** insert.

© UCLES 2016

TeachifyMe.com
Study The Smarter Way

1 Given that $5^{3x} = 7^{4y}$, use logarithms to find the value of $\dfrac{x}{y}$ correct to 4 significant figures. [3]

2 **(i)** Find the quotient and remainder when $2x^3 - 7x^2 - 9x + 3$ is divided by $x^2 - 2x + 5$. [3]

(ii) Hence find the values of the constants p and q such that $x^2 - 2x + 5$ is a factor of $2x^3 - 7x^2 + px + q$. [2]

3 **(i)** Solve the equation $|3u + 1| = |2u - 5|$. [3]

(ii) Hence solve the equation $|3\cot x + 1| = |2\cot x - 5|$ for $0 < x < \frac{1}{2}\pi$, giving your answer correct to 3 significant figures. [2]

4 **(i)** Show that $\sin(\theta + 60°) + \sin(\theta + 120°) \equiv (\sqrt{3})\cos\theta$. [3]

(ii) Hence

(a) find the exact value of $\sin 105° + \sin 165°$, [2]

(b) solve the equation $\sin(\theta + 60°) + \sin(\theta + 120°) = \sec\theta$ for $0° \leqslant \theta \leqslant 180°$. [3]

5 The equation of a curve is $y = 6xe^{\frac{1}{3}x}$. At the point on the curve with x-coordinate p, the gradient of the curve is 40.

(i) Show that $p = 3\ln\left(\dfrac{20}{p+3}\right)$. [4]

(ii) Show by calculation that $3.3 < p < 3.5$. [2]

(iii) Use an iterative formula based on the equation in part **(i)** to find the value of p correct to 3 decimal places. Give the result of each iteration to 5 decimal places. [3]

TeachifyMe.com
Study The Smarter Way

6 **(a)** Find $\displaystyle\int \frac{4+e^x}{2e^{2x}}\,dx$. [3]

(b) Without using a calculator, find $\displaystyle\int_2^{10} \frac{1}{2x+5}\,dx$, giving your answer in the form $\ln k$. [4]

(c)

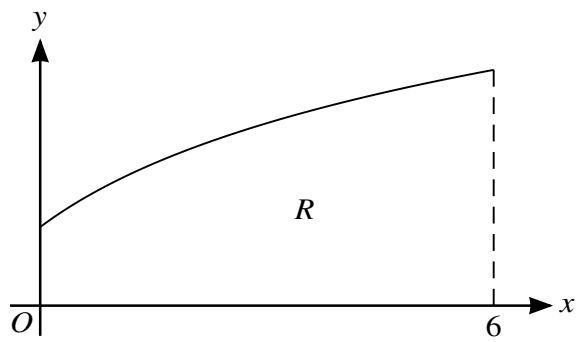

The diagram shows the curve $y = \log_{10}(x+2)$ for $0 \leqslant x \leqslant 6$. The region bounded by the curve and the lines $x = 0$, $x = 6$ and $y = 0$ is denoted by R. Use the trapezium rule with 2 strips to find an estimate of the area of R, giving your answer correct to 1 decimal place. [3]

7

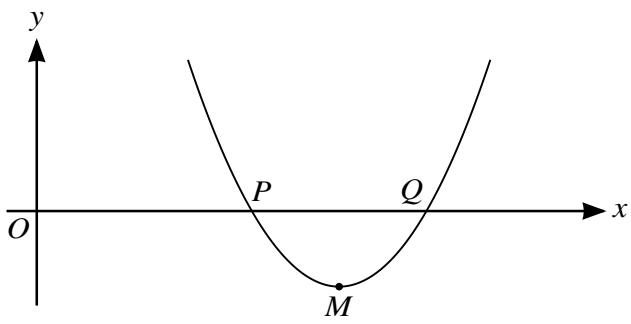

The diagram shows the curve with parametric equations

$$x = 2 - \cos t, \quad y = 1 + 3\cos 2t,$$

for $0 < t < \pi$. The minimum point is M and the curve crosses the x-axis at points P and Q.

(i) Show that $\dfrac{dy}{dx} = -12\cos t$. [4]

(ii) Find the coordinates of M. [2]

(iii) Find the gradient of the curve at P and at Q. [4]

TeachifyMe.com
Study The Smarter Way

BLANK PAGE

Permission to reproduce items where third-party owned material protected by copyright is included has been sought and cleared where possible. Every reasonable effort has been made by the publisher (UCLES) to trace copyright holders, but if any items requiring clearance have unwittingly been included, the publisher will be pleased to make amends at the earliest possible opportunity.

To avoid the issue of disclosure of answer-related information to candidates, all copyright acknowledgements are reproduced online in the Cambridge International Examinations Copyright Acknowledgements Booklet. This is produced for each series of examinations and is freely available to download at www.cie.org.uk after the live examination series.

Cambridge International Examinations is part of the Cambridge Assessment Group. Cambridge Assessment is the brand name of University of Cambridge Local Examinations Syndicate (UCLES), which is itself a department of the University of Cambridge.

© UCLES 2016